Name: _____

Name the Moon Phase

Moon Phases

NEW MOON	WAXING CRESCENT	FIRST QUARTER	WAXING GIBBOUS
FULL MOON	WANING GIBBOUS	LAST QUARTER	WANING CRESCENT

Fill in the correct Moon phase for each picture below.

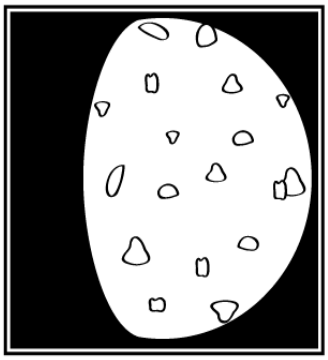

_____

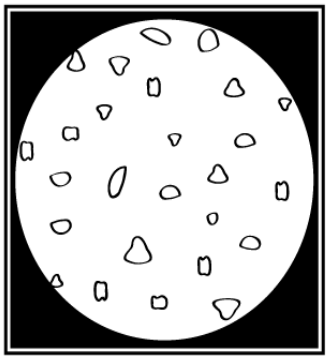

_____

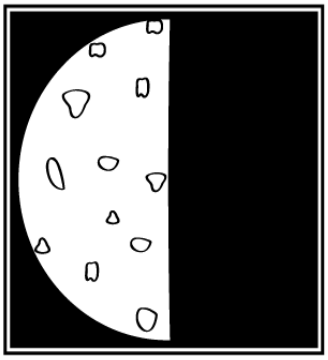

_____

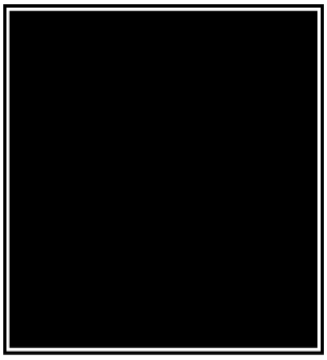

_____

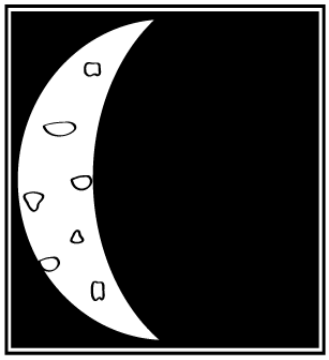

_____

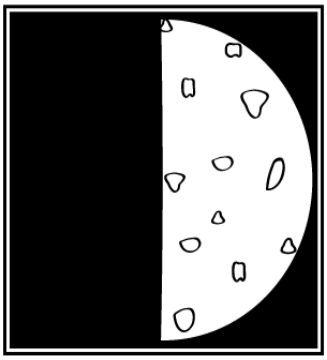

_____

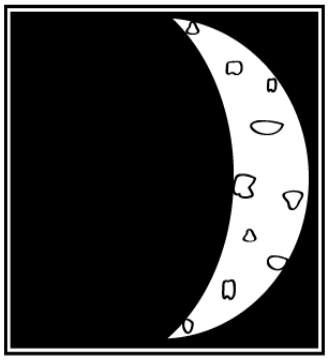

_____

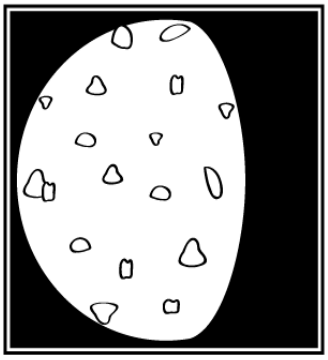

_____

ANSWER KEY

Name the Moon Phase

Moon Phases

NEW MOON	WAXING CRESCENT	FIRST QUARTER	WAXING GIBBOUS
FULL MOON	WANING GIBBOUS	LAST QUARTER	WANING CRESCENT

Fill in the correct Moon phase for each picture below.

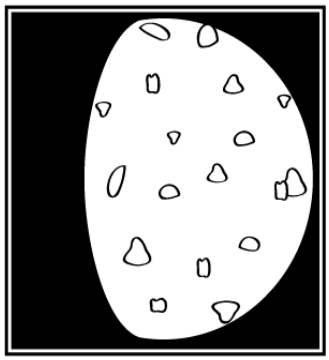

WAXING GIBBOUS

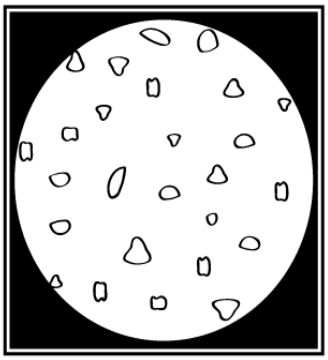

FULL MOON

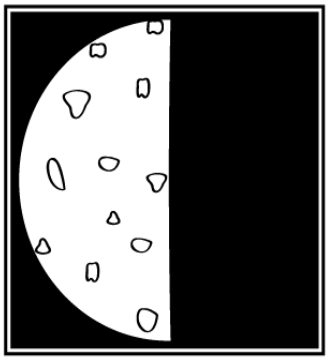

LAST QUARTER

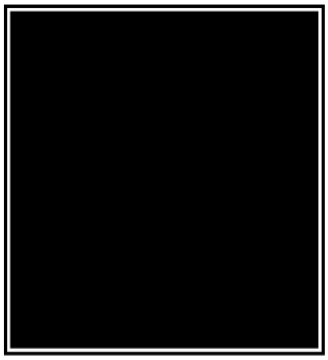

NEW MOON

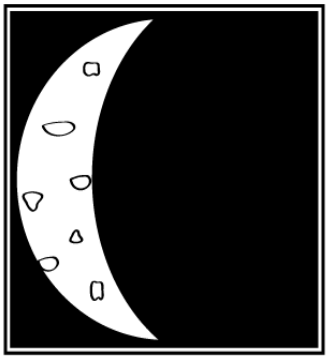

WANING CRESCENT

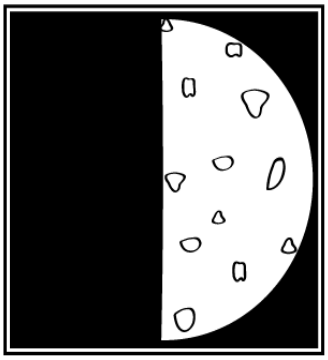

FIRST QUARTER

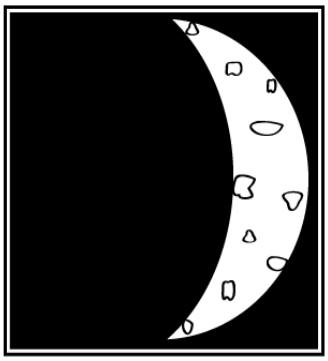

WAXING CRESCENT

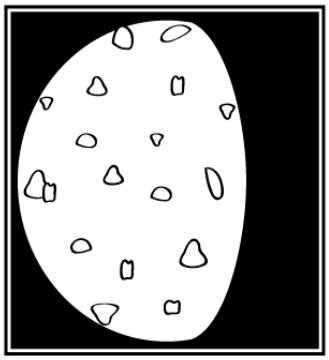

WANING GIBBOUS